Subtract The Triangles

1.

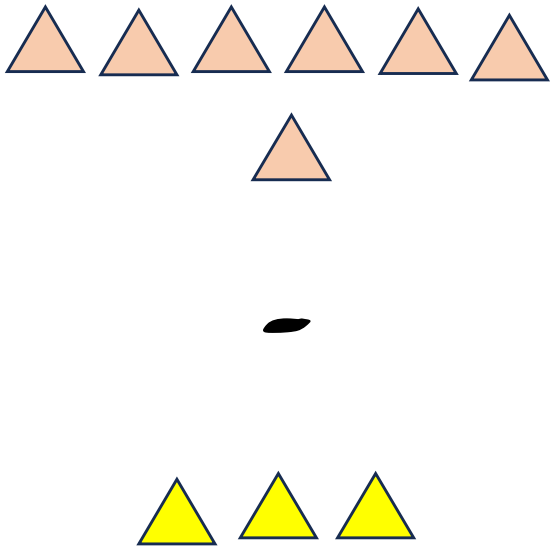

=

Draw remaining Triangles Here

Answer

2.

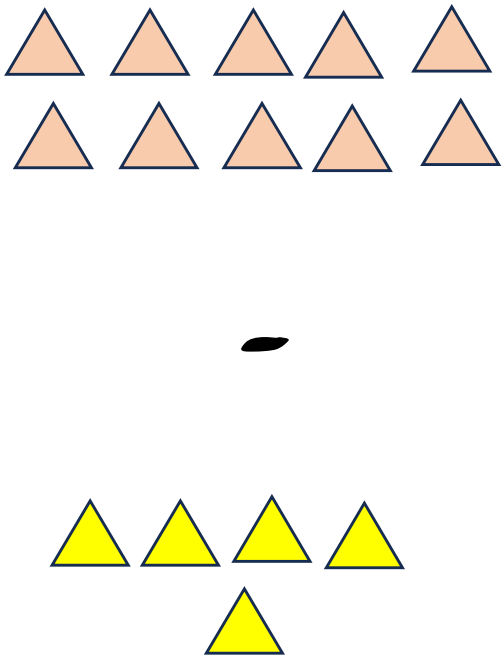

=

Draw remaining Triangles Here

Answer

Visit https://www.besthomeschool4me.com/ For More Worksheets

Subtract The Triangles

1.

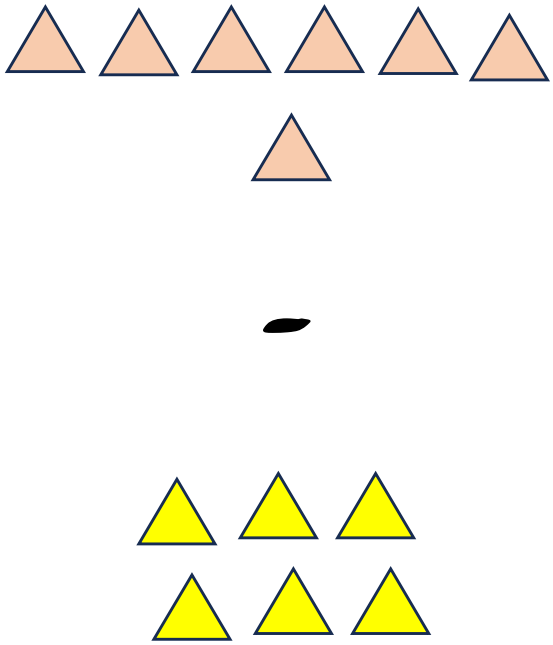

=

Draw remaining Triangles Here

Answer

2.

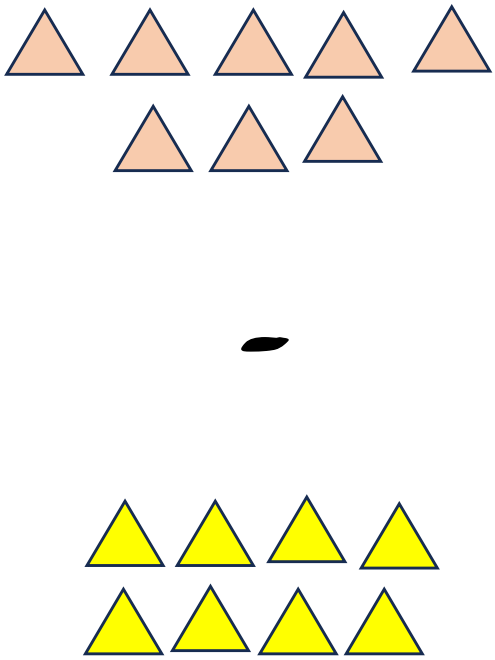

=

Draw remaining Triangles Here

Answer

Visit https://www.besthomeschool4me.com/ For More Worksheets

Subtract The Triangles

1.

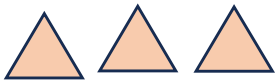

-

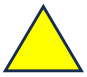

=

Draw remaining Triangles Here

Answer

2.

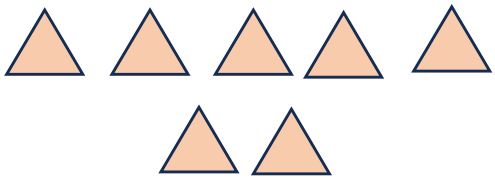

-

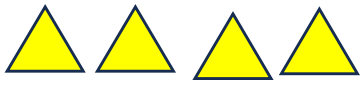

=

Draw remaining Triangles Here

Answer

Visit https://www.besthomeschool4me.com/ For More Worksheets

Subtract The Triangles

1.

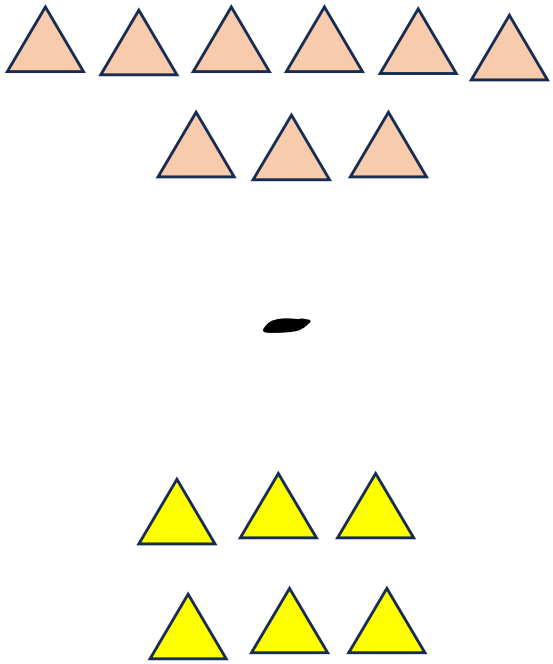

=

Draw remaining Triangles Here

Answer

2.

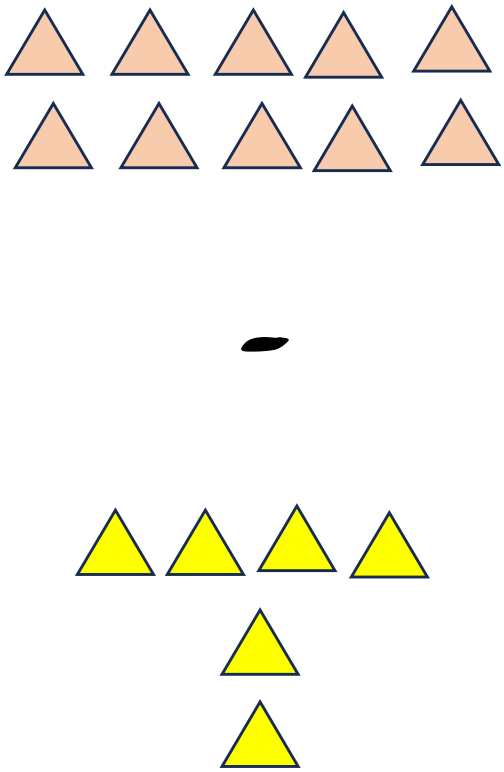

=

Draw remaining Triangles Here

Answer

Visit https://www.besthomeschool4me.com/ For More Worksheets

Subtract The Triangles

1.

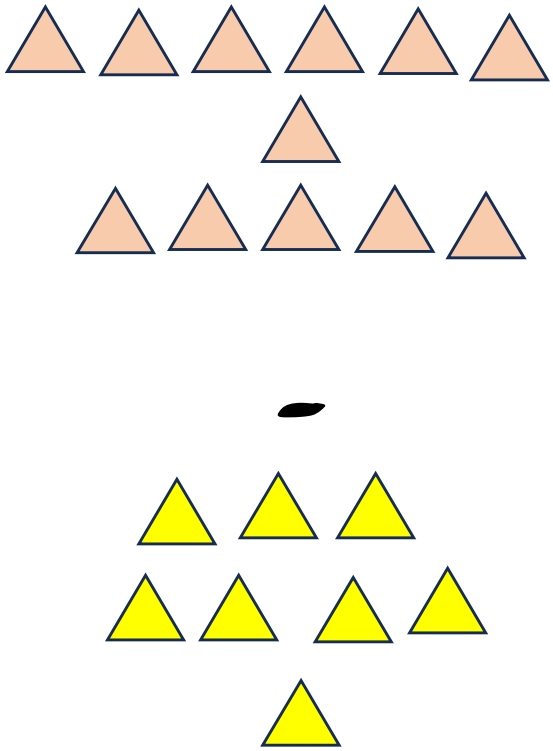

=

Draw remaining Triangles Here

Answer

2.

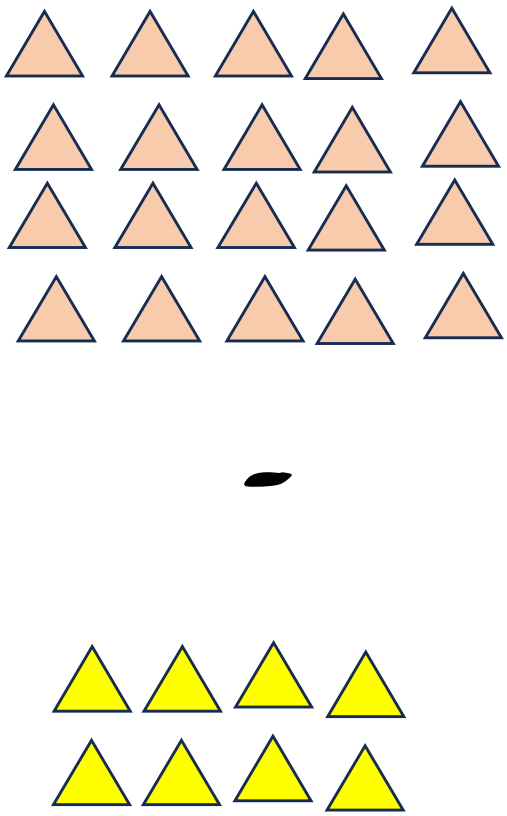

=

Draw remaining Triangles Here

Answer

Visit https://www.besthomeschool4me.com/ For More Worksheets