Count The Triangles and Add Them

1.

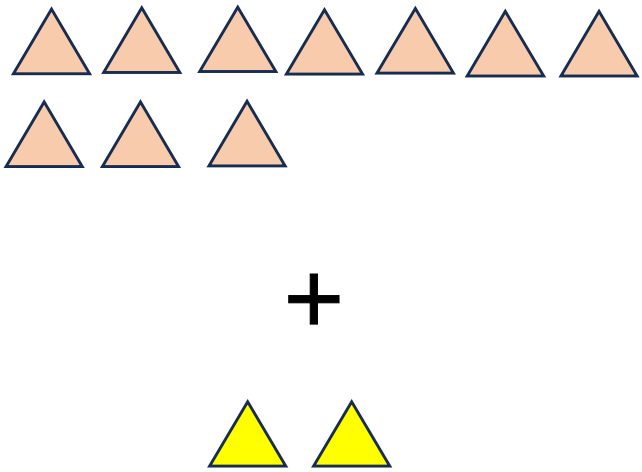

+

=

Draw Total Triangles Here

Total Sum

2.

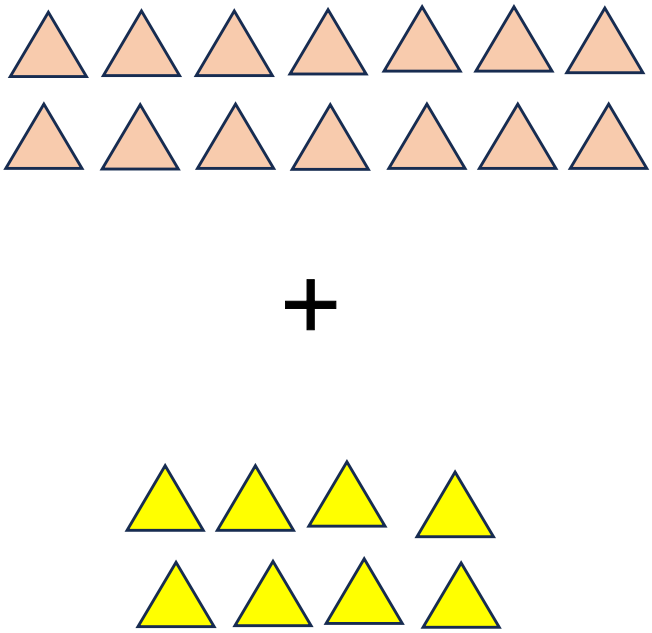

+

=

Draw Total Triangles Here

Total Sum

Visit https://www.besthomeschool4me.com/ For More Worksheets

Count The Triangles and Add Them

1.

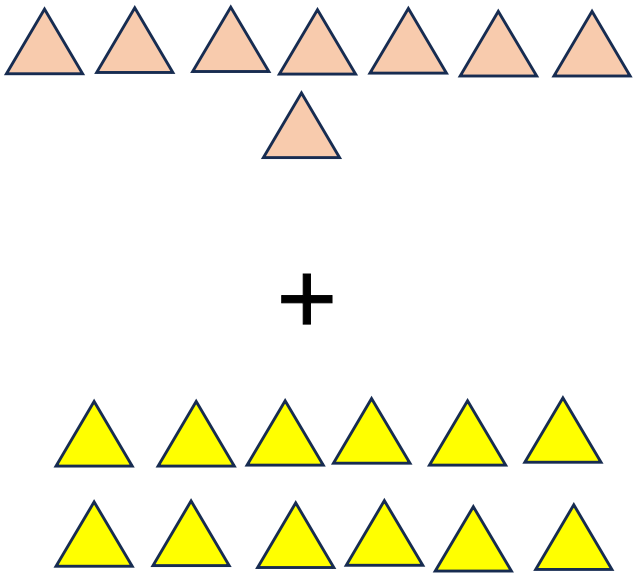

+

=

Draw Total Triangles Here

Total Sum

2.

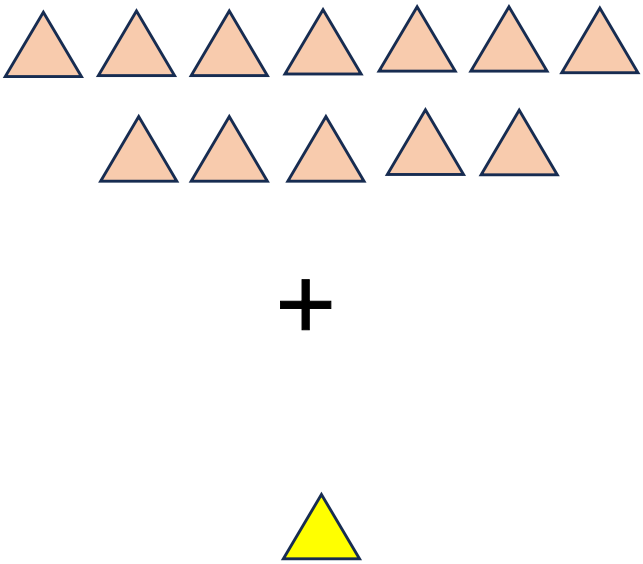

+

=

Draw Total Triangles Here

Total Sum

Visit https://www.besthomeschool4me.com/ For More Worksheets

Count The Triangles and Add Them

1.

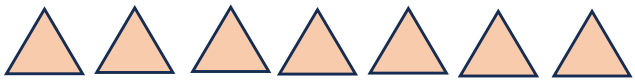

+

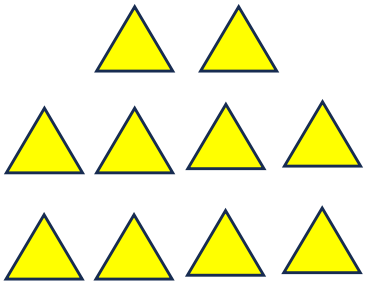

=

Draw Total Triangles Here

Total Sum

2.

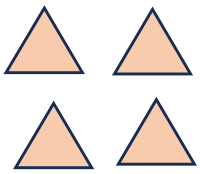

+

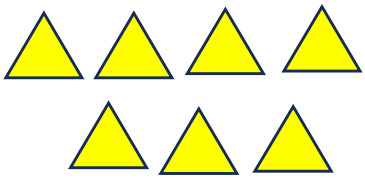

=

Draw Total Triangles Here

Total Sum

Visit https://www.besthomeschool4me.com/ For More Worksheets

Count The Triangles and Add Them

1.

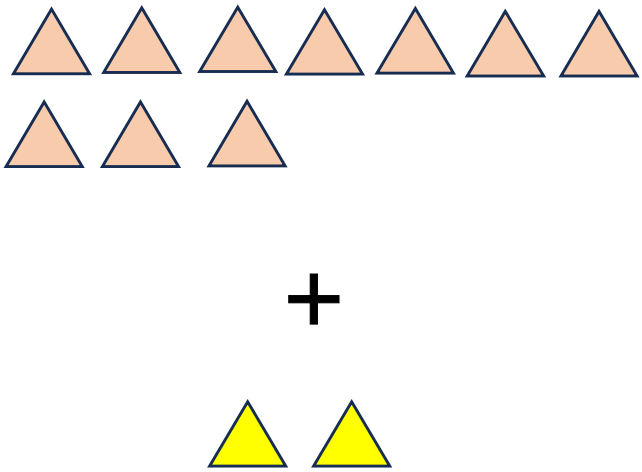

+

=

Draw Total Triangles Here

Total Sum

2.

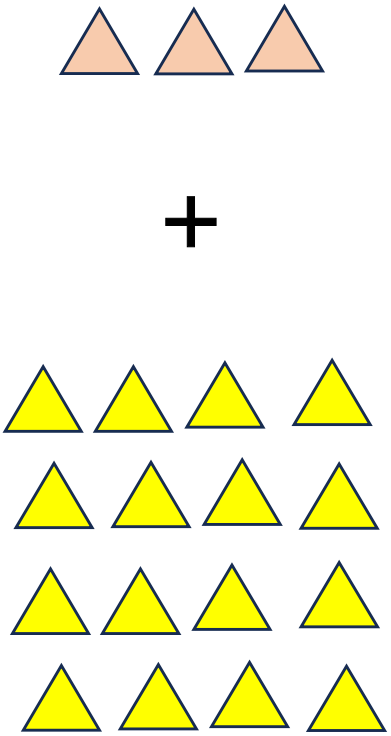

+

=

Draw Total Triangles Here

Total Sum

Visit https://www.besthomeschool4me.com/ For More Worksheets

Count The Triangles and Add Them

1.

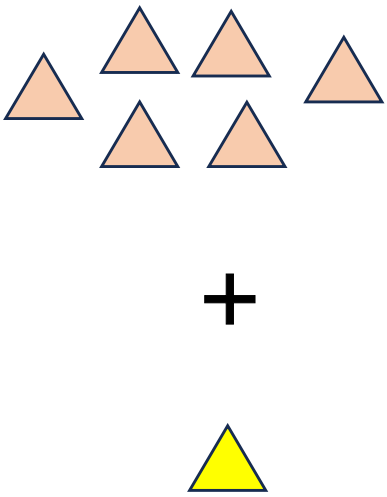

+

=

Draw Total Triangles Here

Total Sum

2.

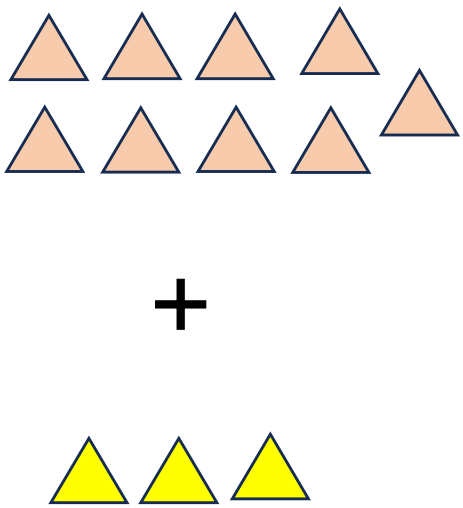

+

=

Draw Total Triangles Here

Total Sum

Visit https://www.besthomeschool4me.com/ For More Worksheets